19.6.20 GREEN group

Record your answers in your blue book.

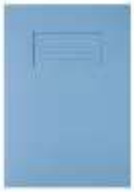

Add the coins.

1p	2p	5p	10p	20p
1 penny	2 pence	5 pence	10 pence	20 pence

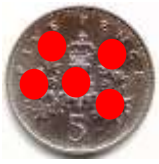	+	2p	=	p
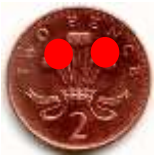	+	4p	=	p
3p	+	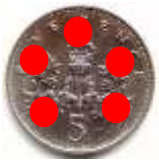	=	p
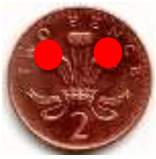	+	2p	=	p
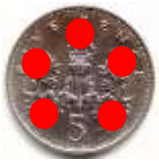	+	1p	=	p
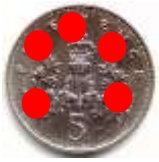	+	5p	=	p