19.6.20 BLUE group

Record your answers in your blue book.

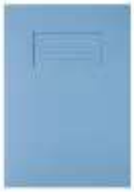

Add the coins.

1p	2p	5p	10p	20p
1 penny	2 pence	5 pence	10 pence	20 pence

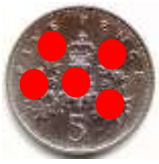	+ 12p	=	p
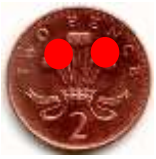	+ 14p	=	p
13p + 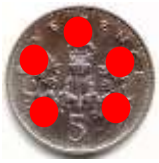		=	p
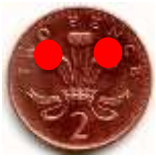	+ 12p	=	p
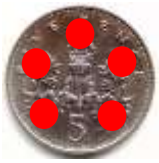	+ 11p	=	p
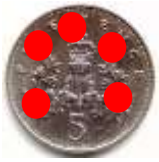	+ 15p	=	p