Using pounds and pence

A. What do the coins in each box add up to? Use £ or p for each total.

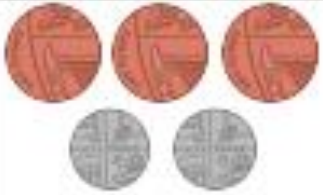	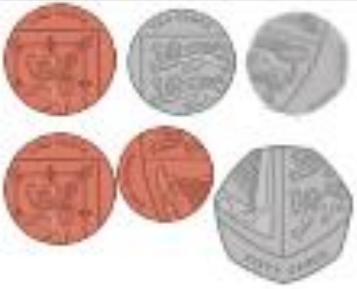	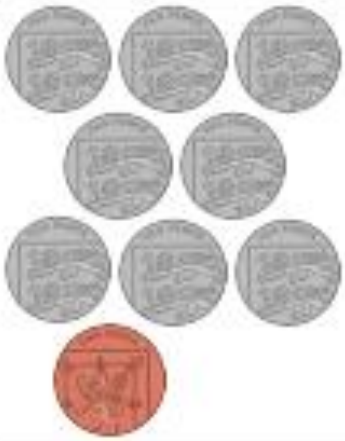
1.	2.	3.
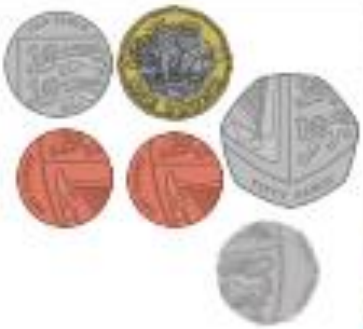	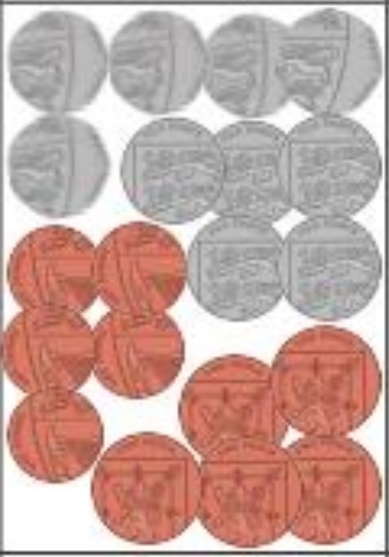	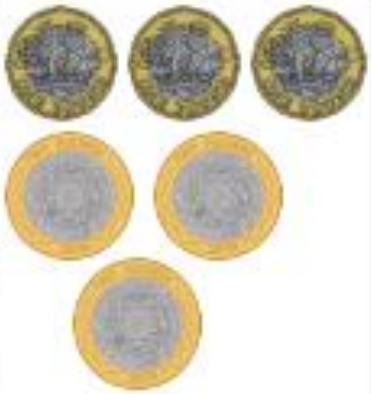
4.	5.	6.